NAPLAN NATIONAL ASSESSMENT PROGRAM Literacy and Numeracy

acara AUSTRALIAN CURRICULUM, ASSESSMENT AND REPORTING AUTHORITY

YEAR 7

Example test

NUMERACY
NON-CALCULATOR

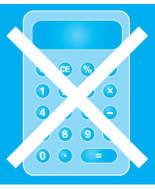

SESSION 2

0:40

Time available for students to complete test: 40 minutes

Use 2B or HB pencil only

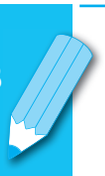

© Australian Curriculum, Assessment and Reporting Authority.

YEAR 7 NUMERACY (NON-CALCULATOR)

1 Which one of these has the same value as 12×3 ?

- $10 + 3 + 2$
- $10 \times 3 + 2$
- $10 \times 3 + 3$
- $10 \times 3 + 6$

2

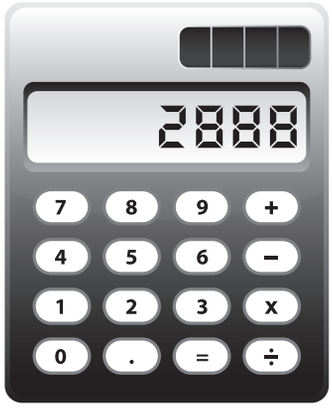

Nick multiplied 38 by 76 on his calculator.
The answer shown was 2888.
Nick then pressed four more buttons.
The answer shown was now 38.

Which four buttons could Nick have pressed to get 38?

- + 7 6 =
- − 7 6 =
- x 7 6 =
- ÷ 7 6 =

3 The table shows the times of 3 of the first 4 swimmers in a race.

1st place	25.38 seconds
2nd place	25.83 seconds
3rd place	?
4th place	26.29 seconds

The time of the swimmer in 3rd place could be

- 25.78 seconds.
- 25.91 seconds.
- 26.31 seconds.
- 26.92 seconds.

4 Another way of writing 6^2 is

- 6×2
- 6×6
- $6 + 6$
- $2 \times 2 \times 2 \times 2 \times 2 \times 2$

© ACARA 2012

5

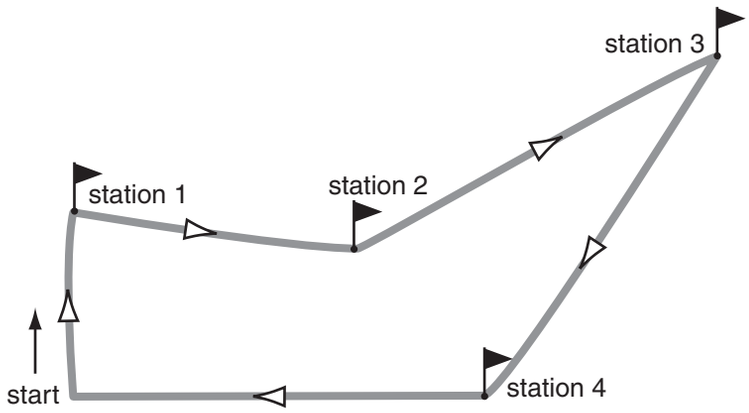

This is a map of a running course.

There are 4 drink stations.

At which drink station do the runners make the greatest change of direction?

station 1 ⬭ station 2 ⬭ station 3 ⬭ station 4 ⬭

6 3.25, 3.0, 2.75, 2.5, 2.25, ...

What is the rule to continue this decimal number pattern?

- ⬭ increase by 0.5
- ⬭ increase by 0.25
- ⬭ decrease by 0.5
- ⬭ decrease by 0.25

7

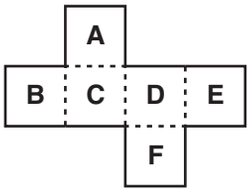

Hannah folds this net to make a cube.

Which face is opposite face C? ☐

© ACARA 2012

8

A rectangular paddock has a perimeter of 50 metres.
Each long side has a length of 15 metres.

What is the length of each short side?

_____ metres

9

A number is multiplied by itself and then 9 is added.
The answer is 13.

What is the number? _____

10

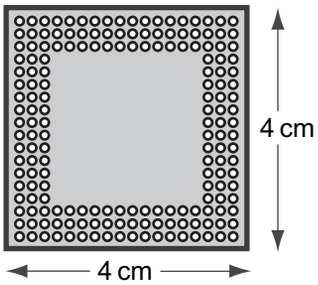

A computer chip has dimensions 8 mm × 8 mm.
A scale drawing is shown below.

What scale is used in the drawing?

- ⬭ 1 cm represents 5 mm
- ⬭ 1 cm represents 2 mm
- ⬭ 2 cm represents 1 mm
- ⬭ 5 cm represents 1 mm

11

Jenny is exactly 3 years old.
Her brother Ken is exactly 17 months old.

How many months older than Ken is Jenny?

13	14	19	21
⬭	⬭	⬭	⬭

© ACARA 2012

12

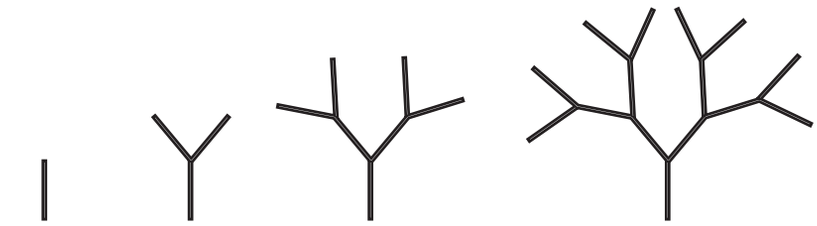

Lucy made 4 tree designs using sticks.
There is a pattern in the way the trees grow.

Tree 1
1 stick

Tree 2
3 sticks

Tree 3
7 sticks

Tree 4
15 sticks

Lucy continues the pattern in the same way.

How many sticks will Tree 5 have?

23 ⬭ 31 ⬭ 35 ⬭ 45 ⬭

13 Bruce is cooking dinner.
The table shows the cooking times for his dinner.

	Cooking time
Chicken	1 hour 40 minutes
Potatoes	20 minutes
Peas	10 minutes

Bruce starts cooking the chicken at 5:10 pm.
He wants everything to finish cooking at the same time.

At what time should Bruce start cooking the peas?

6:20 pm ⬭ 6:30 pm ⬭ 6:40 pm ⬭ 6:50 pm ⬭

14 What is $10 as a percentage of $40?

4% ⬭ 10% ⬭ 25% ⬭ 40% ⬭

© ACARA 2012

15

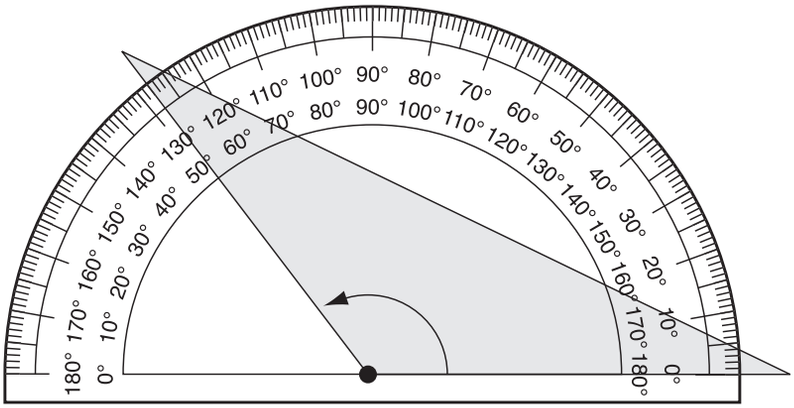

What is the size of the angle in the shaded triangle marked by the arrow?

degrees

16

Helen has 24 red apples and 12 green apples.

What fraction of the apples are green?

$\frac{1}{2}$ $\frac{1}{3}$ $\frac{1}{4}$ $\frac{1}{12}$

17

This table shows the results of a survey on mobile phone bills.

Monthly bill

Age	$20 or less	Greater than $20 and less than $30	$30 or more
Under 20	12	28	18
20 – 40	8	14	13
Over 40	15	17	12

In total, how many people under the age of 20 had a monthly bill of **less than $30**?

© ACARA 2012

18

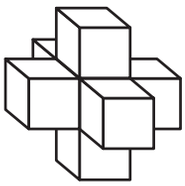

This 3D symmetrical object is made by joining cubes.
It is then painted.

How many faces are painted? ☐

19 These are four number cards.

0	2	4	5

Use each card once to make this number sentence true.

☐☐☐ × ☐ = 2010

20 37.9 × 10 =

- 3790
- 3709
- 37.90
- 379

21

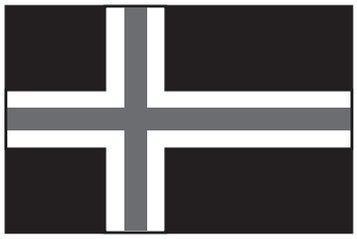

How many lines of symmetry does the design on this flag have?

- 4
- 3
- 2
- 1

© ACARA 2012

22

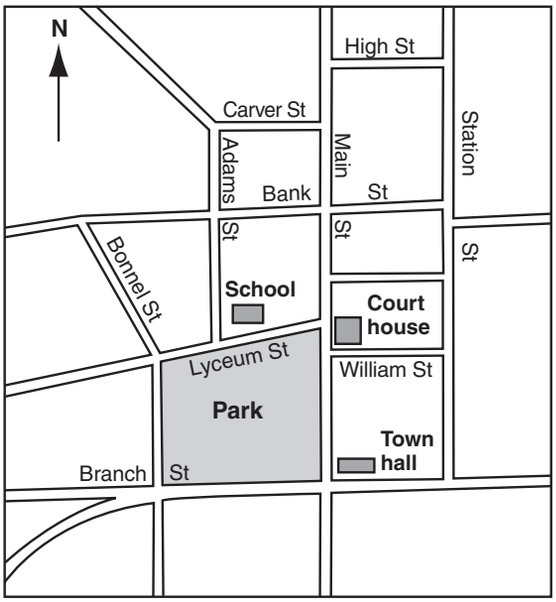

Jill lives in a street that runs directly north–south.
Her house is north of the park and west of the school.

What street does Jill live in?

Adams St ⬭ Bonnel St ⬭ Station St ⬭ Main St ⬭

23

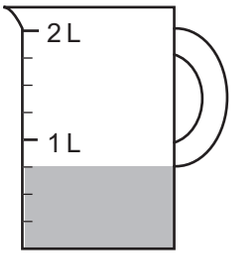

This jug has some milk in it.

If Eve adds an extra 500 mL of milk to the jug,
how many millilitres (mL) of milk will then be in the jug?

[ ] mL

© ACARA 2012

24 This object was made using identical cubes.

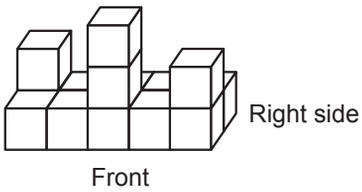

This is a drawing of the view from the front.

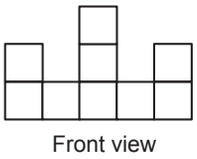

Which drawing shows the view from the right side?

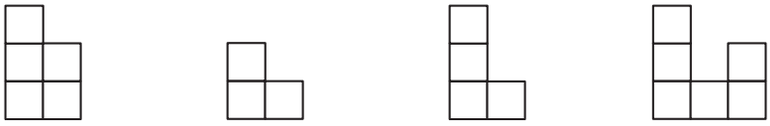

25

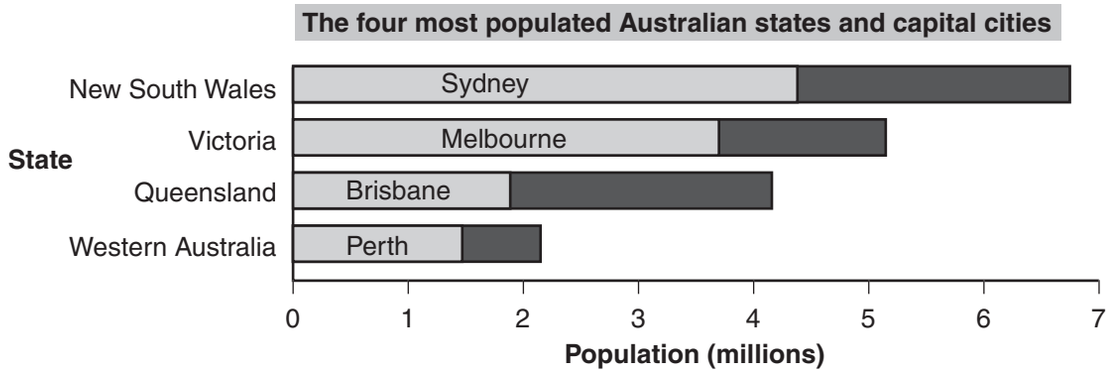

Each bar of this graph shows the population of a state and the population of its capital city.

Which of these states has the lowest percentage of its population living in its capital city?

- New South Wales
- Victoria
- Queensland
- Western Australia

© ACARA 2012

26

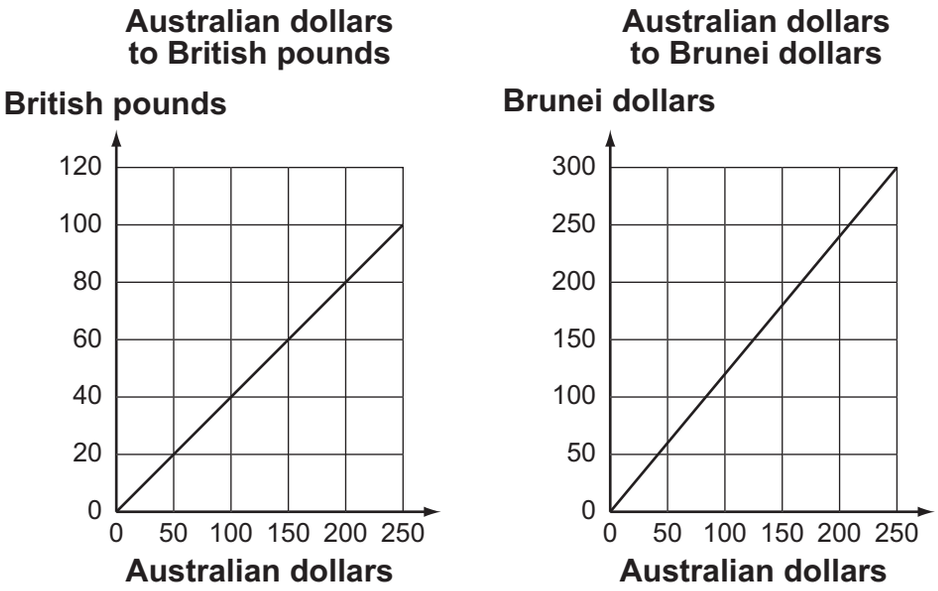

Alex uses these two conversion graphs.

How many Brunei dollars are equal in value to 50 British pounds?

[ ] Brunei dollars

27

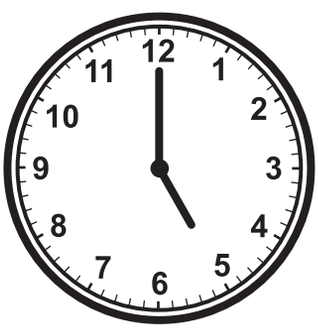

This clock shows 5 o'clock.

What is the size of the smaller angle between the minute and hour hands? [ ] degrees

28 What is the answer to 6.6 ÷ 0.3?

0.022 ⬭ 0.22 ⬭ 2.2 ⬭ 22 ⬭

© ACARA 2012

29

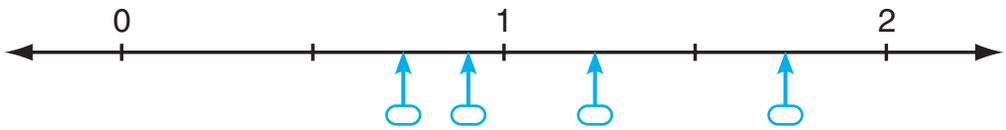

Which arrow is pointing closest to the location of $\frac{3}{4}$ on this number line?

30 Ben has 2 identical pizzas.
He cuts one pizza equally into 4 large slices.
He then cuts the other pizza equally into 8 small slices.
A large slice weighs 32 grams more than a small slice.

What is the mass of one whole pizza?

☐ grams

31 The dimensions of a large room are double the dimensions of a small room.

Both rooms are rectangular prisms. The volume of the small room is 10 cubic metres.

What is the volume of the large room?

- ⬭ 20 cubic metres
- ⬭ 40 cubic metres
- ⬭ 80 cubic metres
- ⬭ 160 cubic metres

© ACARA 2012

32

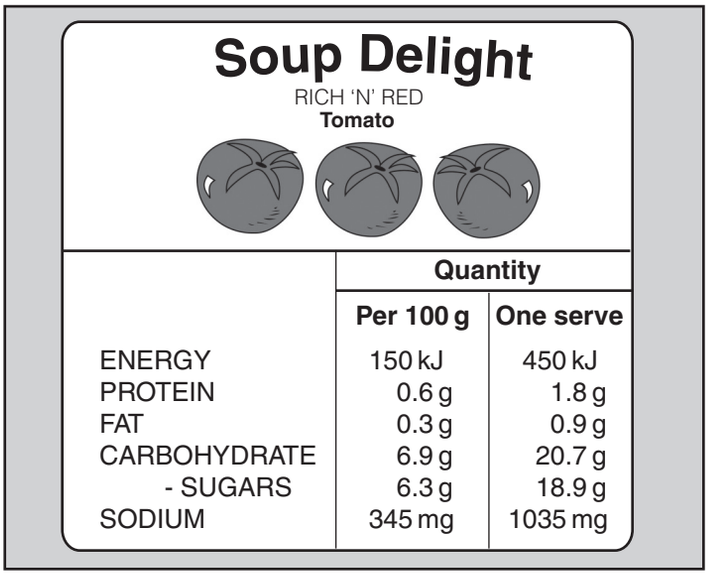

This is the label from a can of soup.

Soup Delight

RICH 'N' RED

Tomato

	Quantity	
	Per 100 g	**One serve**
ENERGY	150 kJ	450 kJ
PROTEIN	0.6 g	1.8 g
FAT	0.3 g	0.9 g
CARBOHYDRATE	6.9 g	20.7 g
- SUGARS	6.3 g	18.9 g
SODIUM	345 mg	1035 mg

What is the mass of one serve of this soup? _____ grams

STOP – END OF TEST

© ACARA 2012